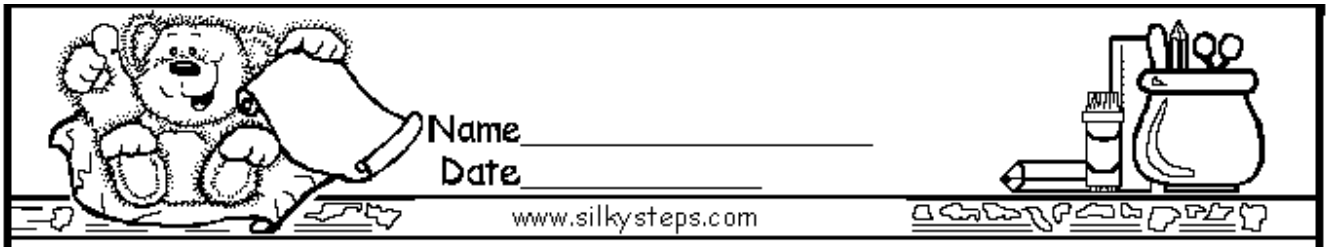

1. 2. 3. 4. 5. 6. 7. 8. 9. 10.

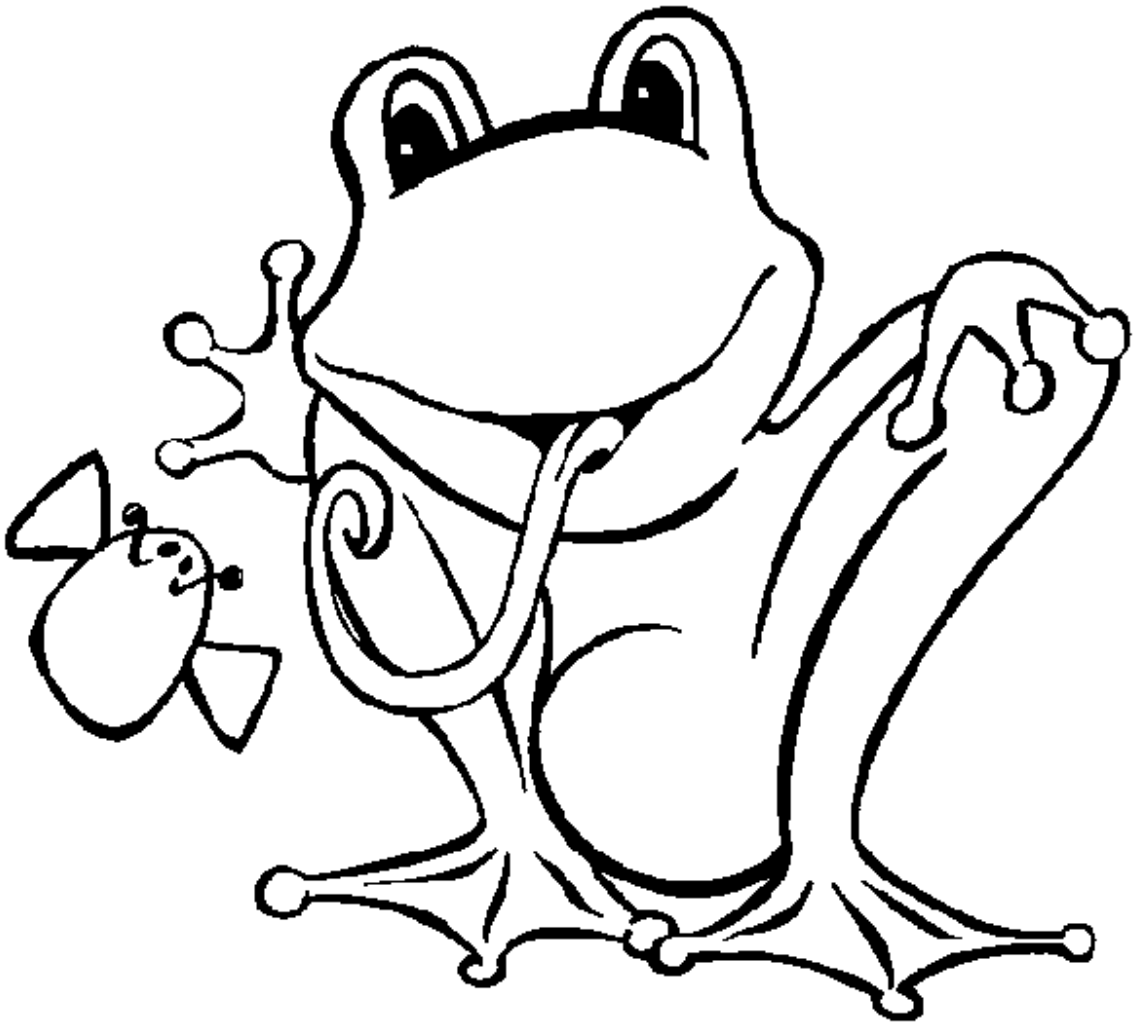

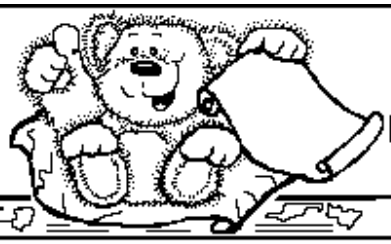

How many flies is frog trying to catch?
Write your answer inside the fly.

Name_____

Date_____

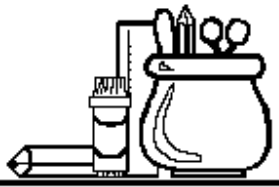

www.silkysteps.com

1. 2. 3. 4. 5. 6. 7. 8. 9. 10.

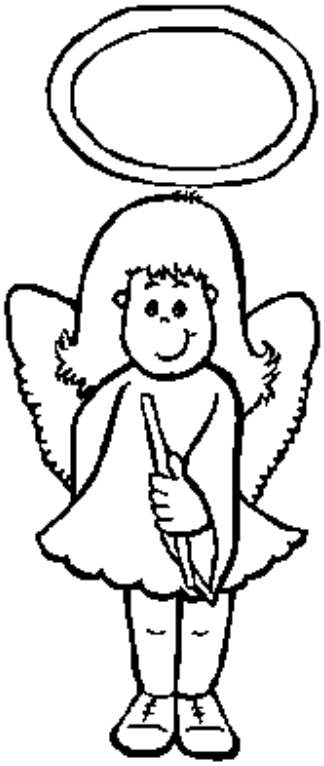

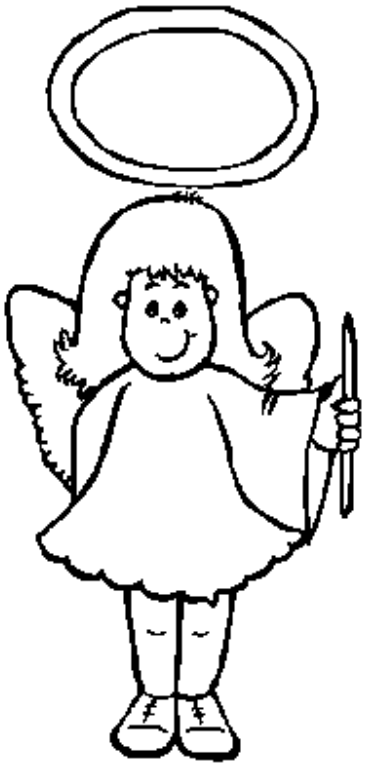

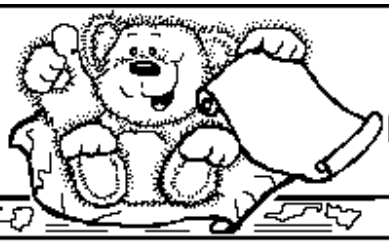

How many angels with wands can you see?
Write your answer inside their halos.

Name_____

Date_____

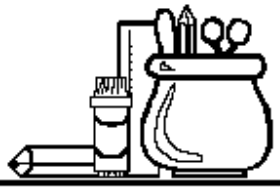

www.silkysteps.com

1. 2. 3. 4. 5. 6. 7. 8. 9. 10.

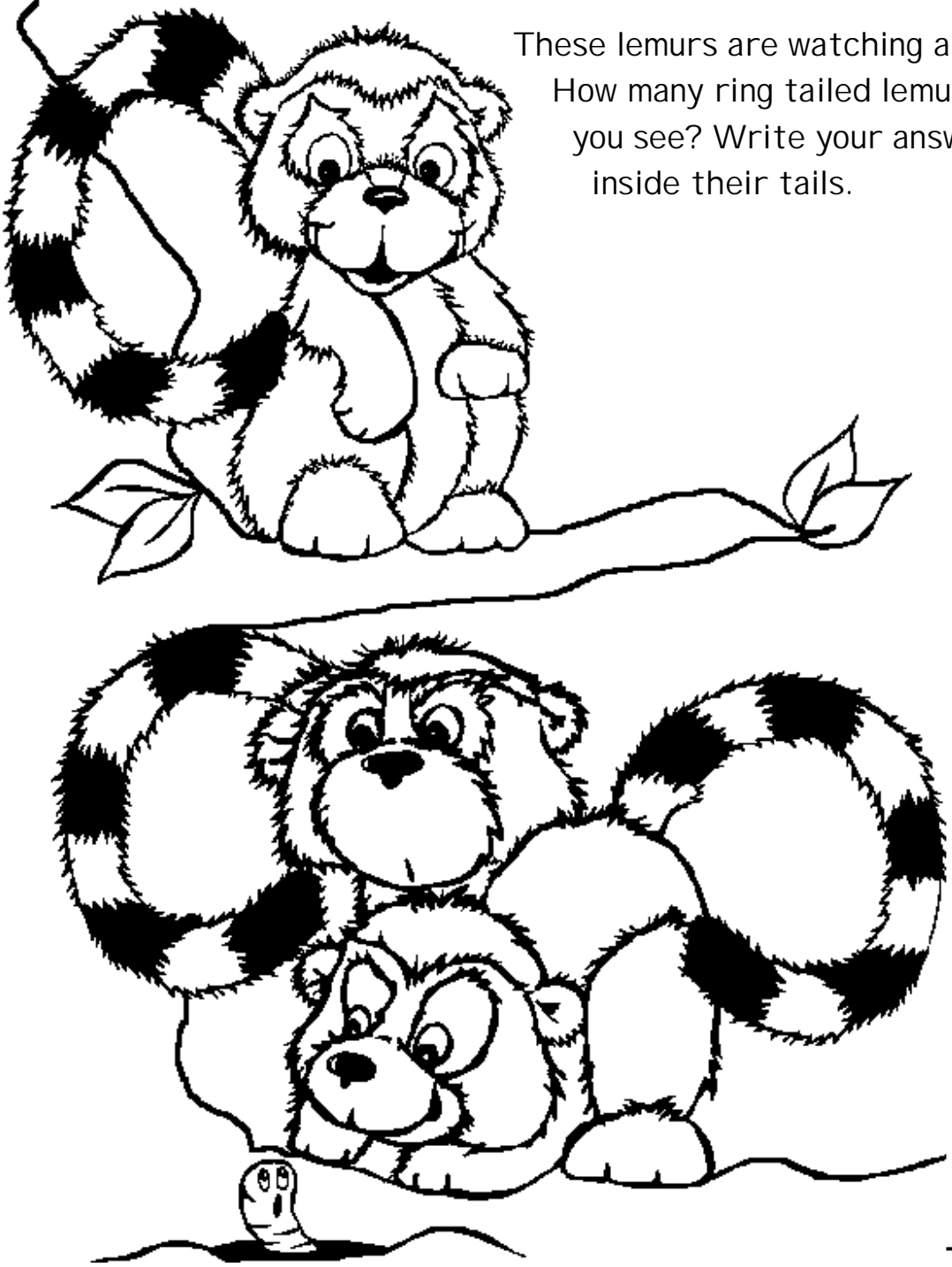

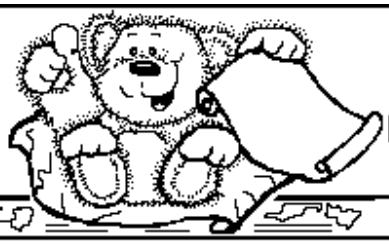

These lemurs are watching a worm! How many ring tailed lemurs can you see? Write your answer inside their tails.

Name_____

Date_____

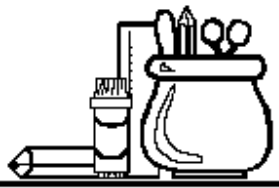

www.silkysteps.com

1. 2. 3. 4. 5. 6. 7. 8. 9. 10.

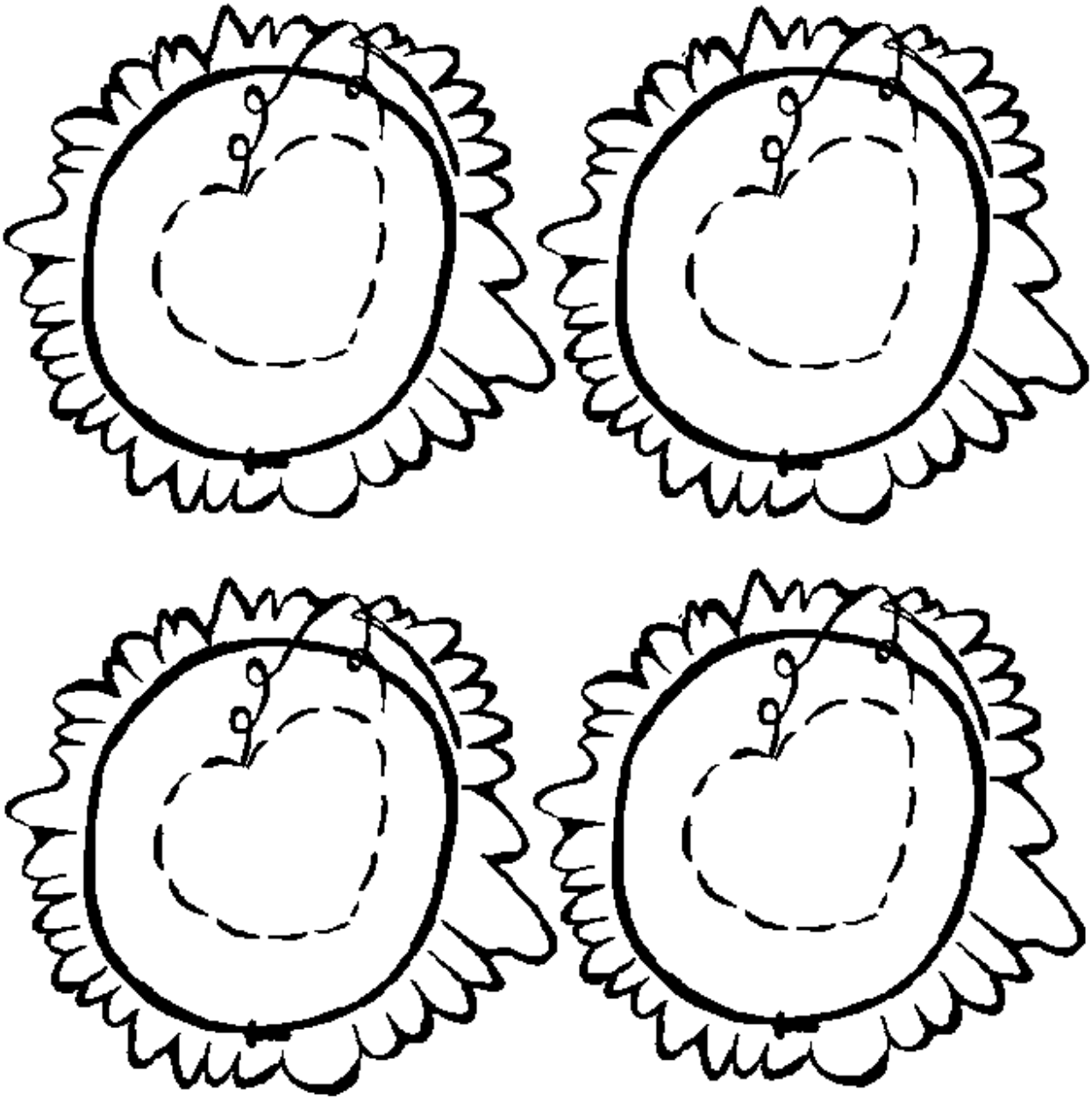

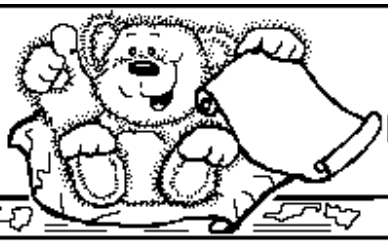

How many tapestries are being sewn?

Write your answer inside the heart.

Name_____

Date_____

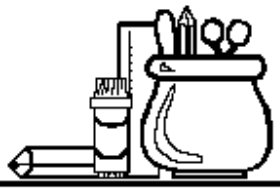

www.silkysteps.com

1. 2. 3. 4. 5. 6. 7. 8. 9. 10.

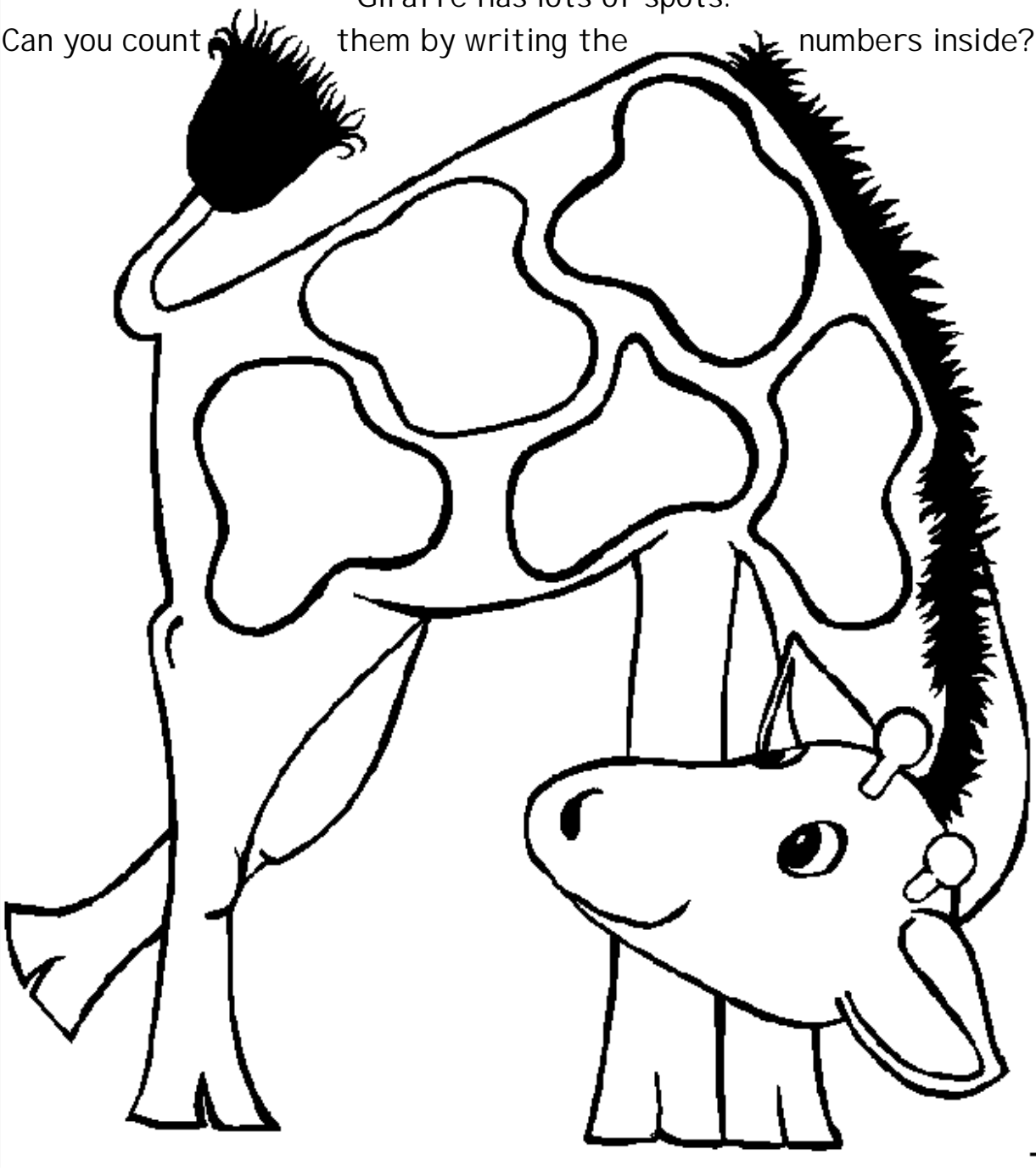

Giraffe has lots of spots.

Can you count them by writing the numbers inside?

Name_____

Date_____

www.silkysteps.com

1. 2. 3. 4. 5. 6. 7. 8. 9. 10.

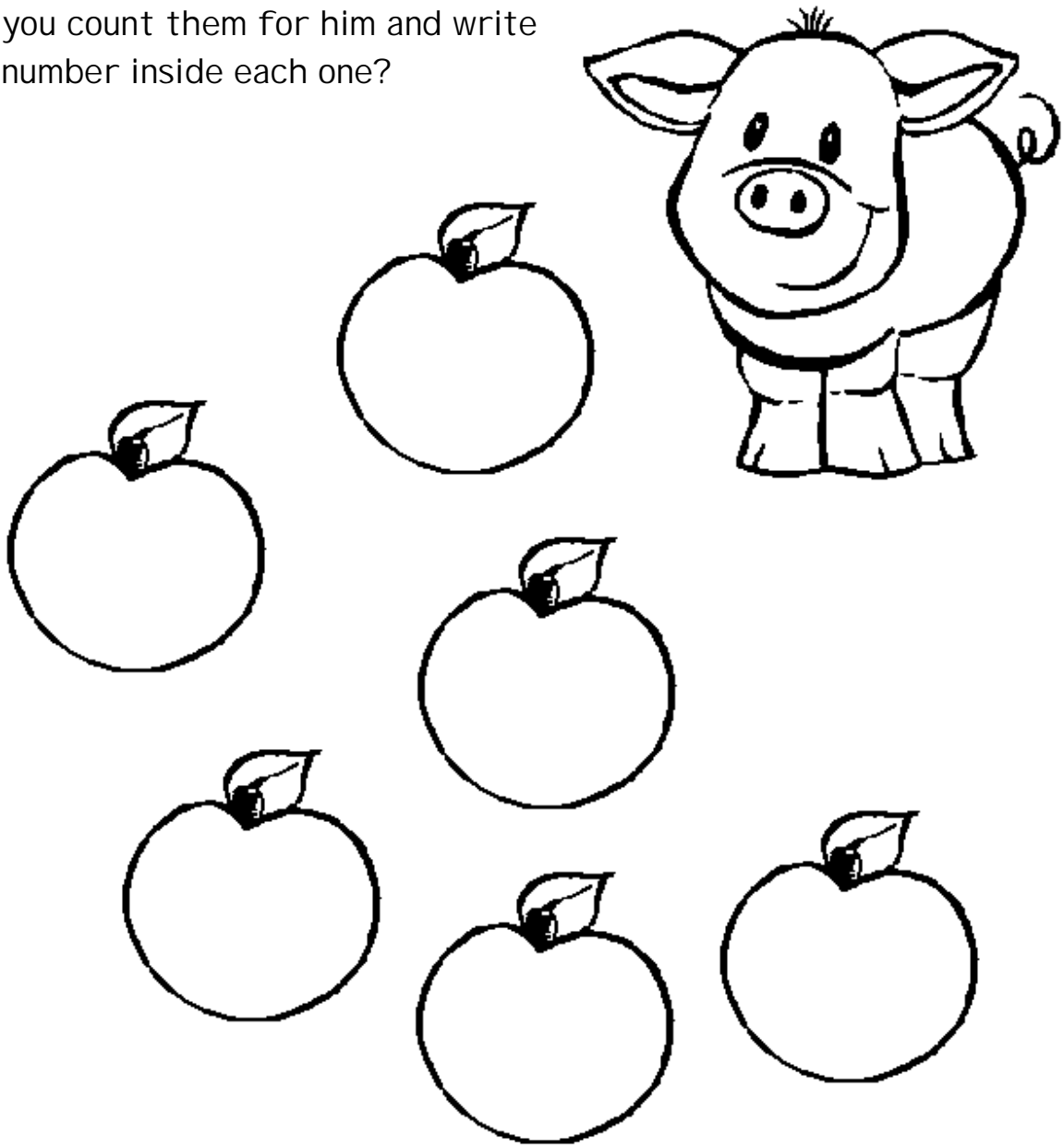

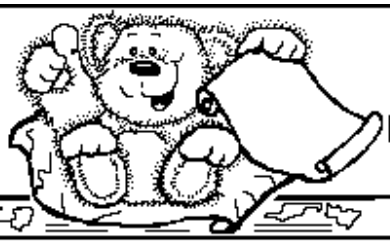

This lucky pig has found some apples. He would like to know how many. Can you count them for him and write the number inside each one?

Name_____

Date_____

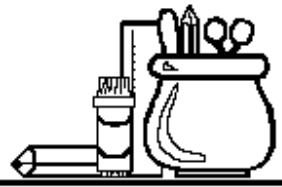

www.silkysteps.com

1. 2. 3. 4. 5. 6. 7. 8. 9. 10.

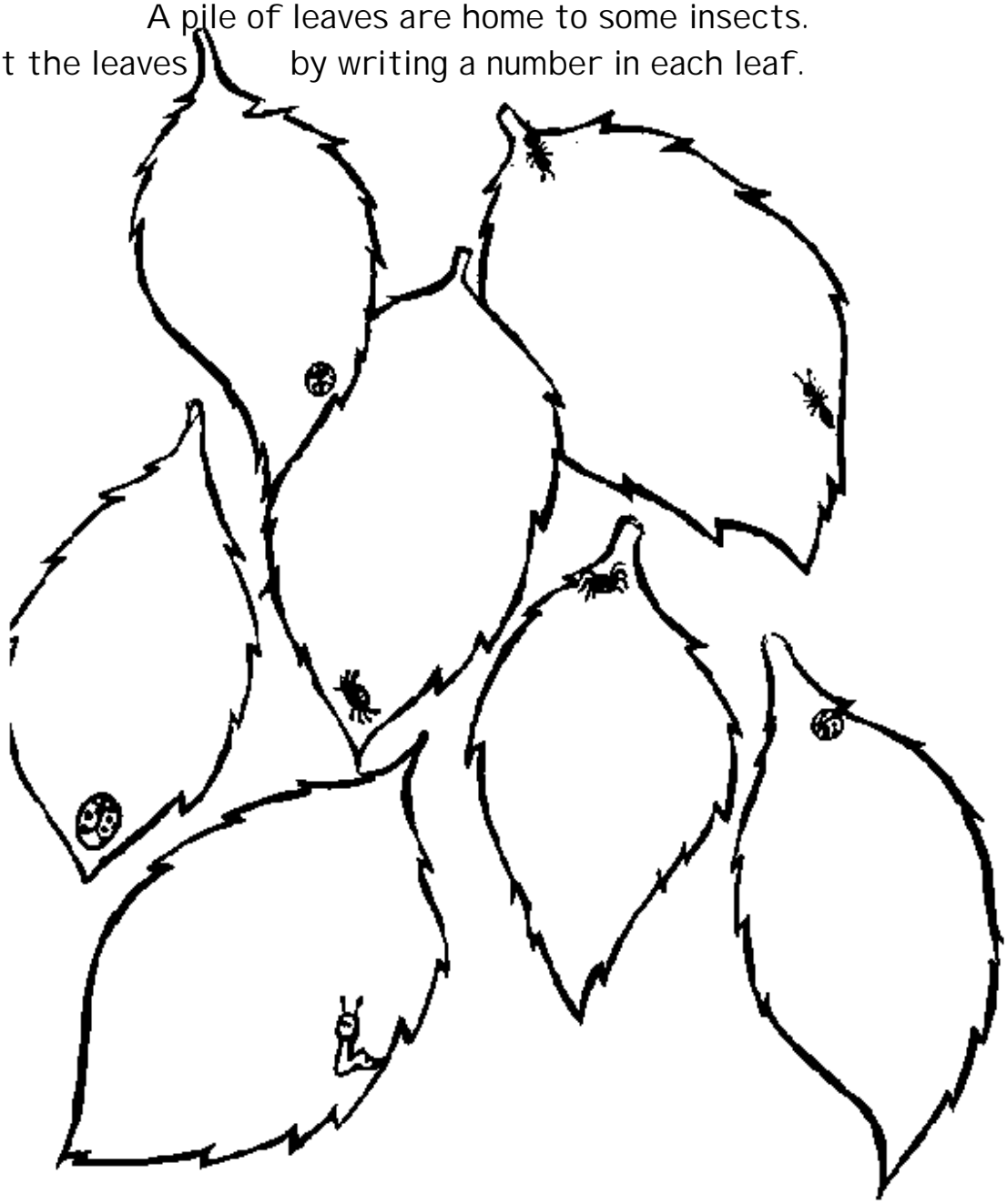

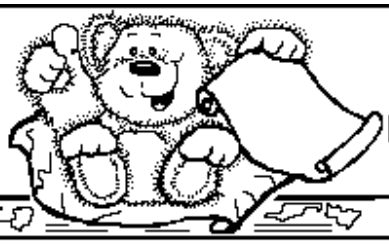

A pile of leaves are home to some insects.

Count the leaves by writing a number in each leaf.

Name_____

Date_____

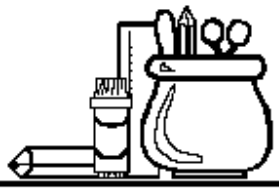

www.silkysteps.com

1. 2. 3. 4. 5. 6. 7. 8. 9. 10.

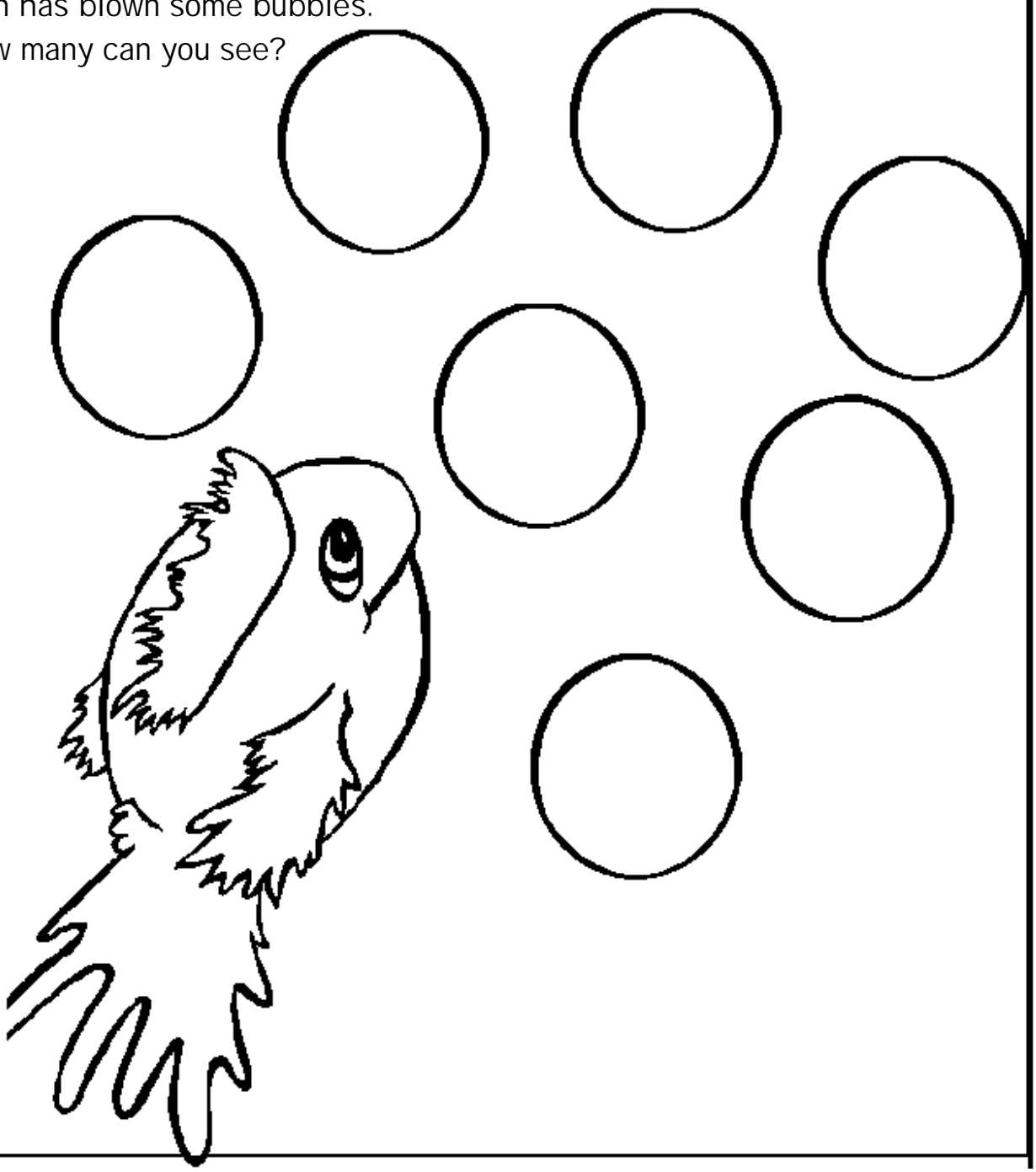

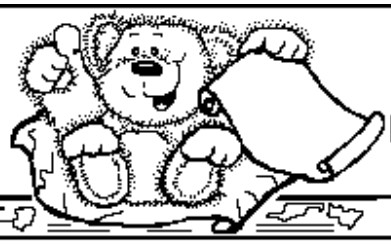

Fish has blown some bubbles.
How many can you see?

Name_____

Date_____

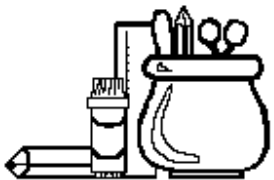

www.silkysteps.com

1. 2. 3. 4. 5. 6. 7. 8. 9. 10.

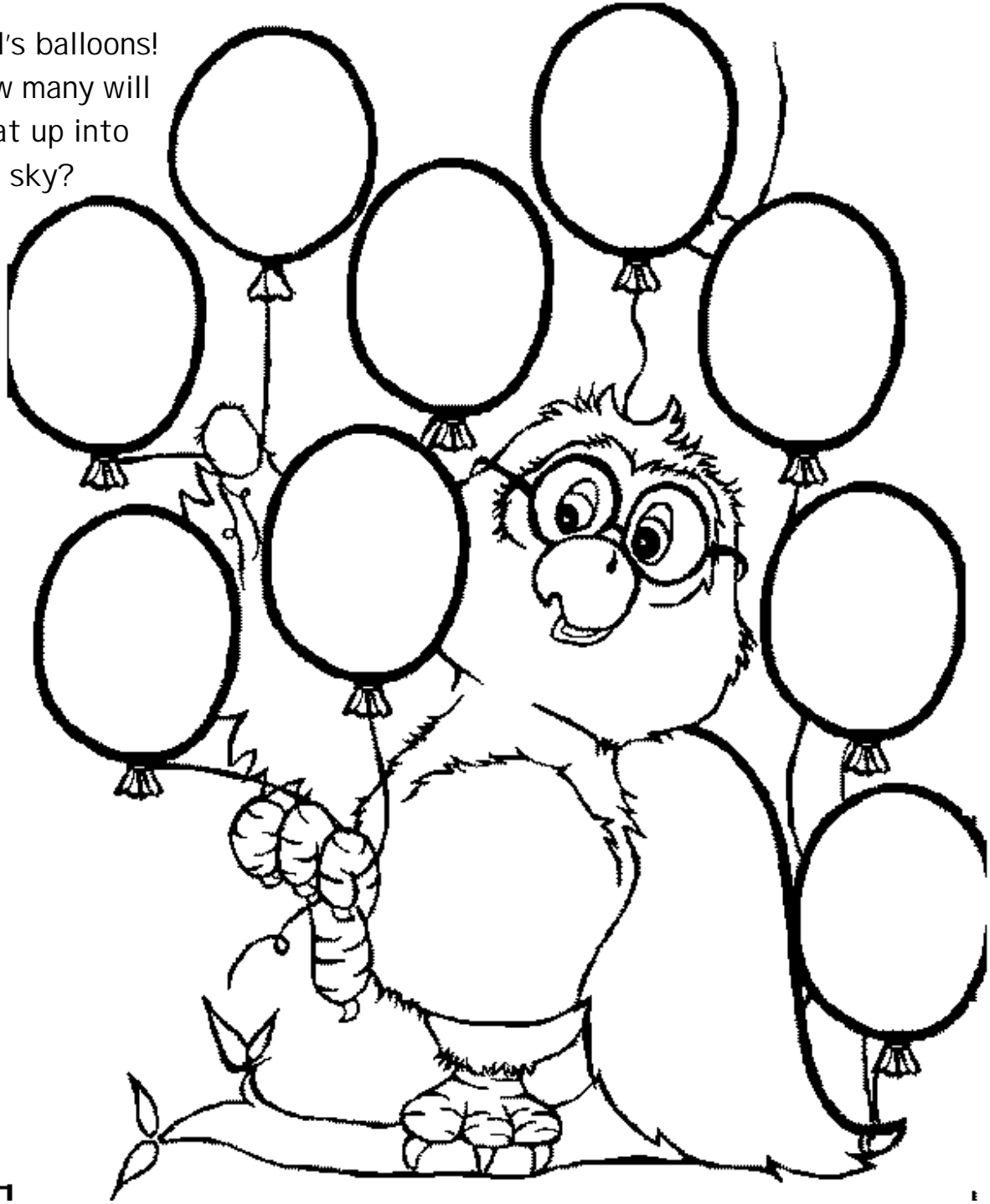

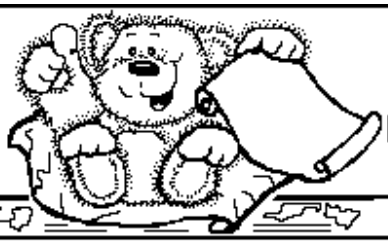

Owl's balloons! How many will float up into the sky?

Name_____

Date_____

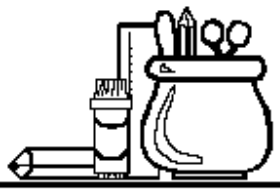

www.silkysteps.com

1. 2. 3. 4. 5. 6. 7. 8. 9. 10.

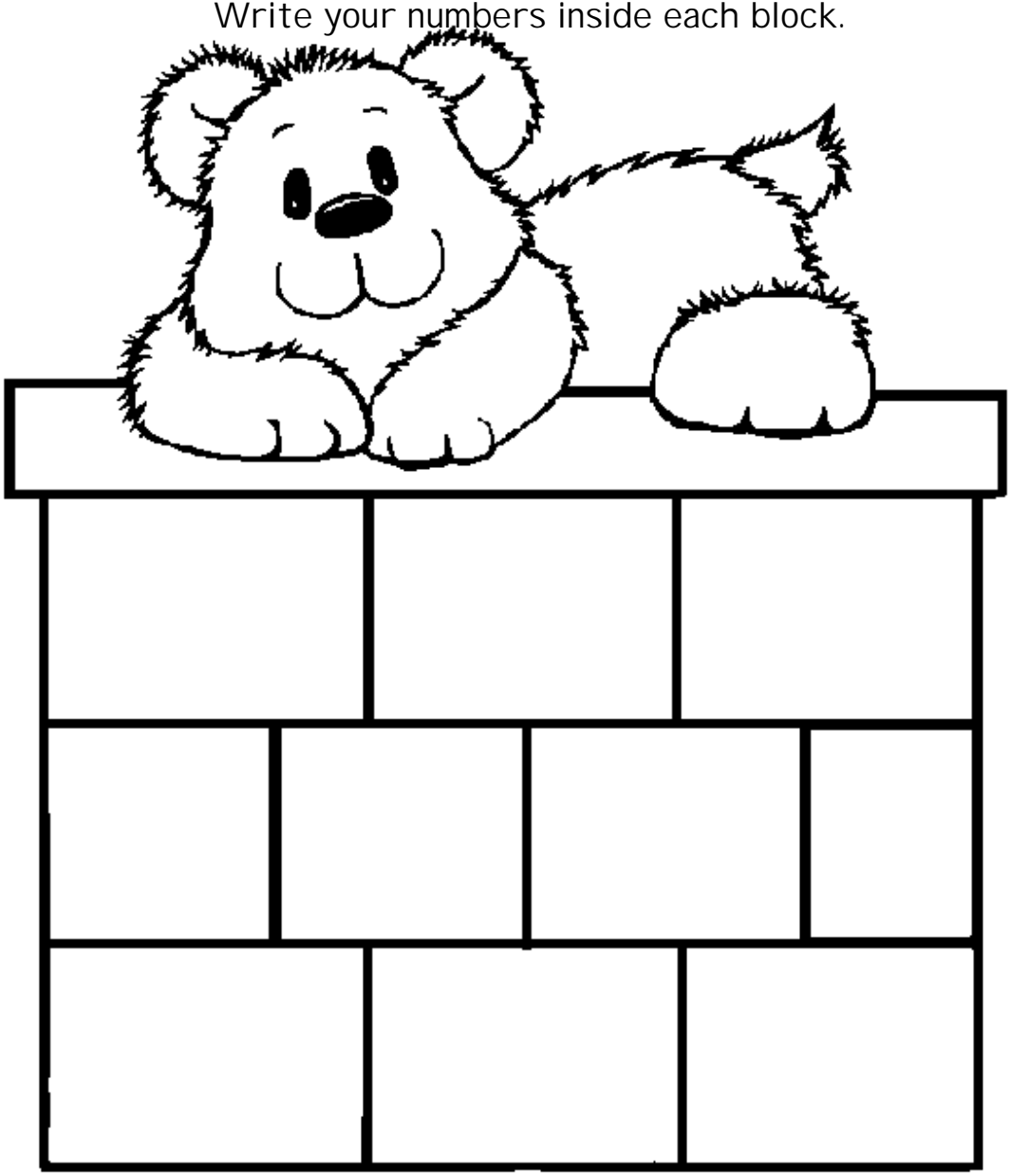

Bear loves climbing walls.
How many bricks are there in this one?
Write your numbers inside each block.